Problem Solving

Week 2 - One a day

3 4
5

REGENT STUDIES
Focused education on life's walk!
www.regentstudies.com

Monday

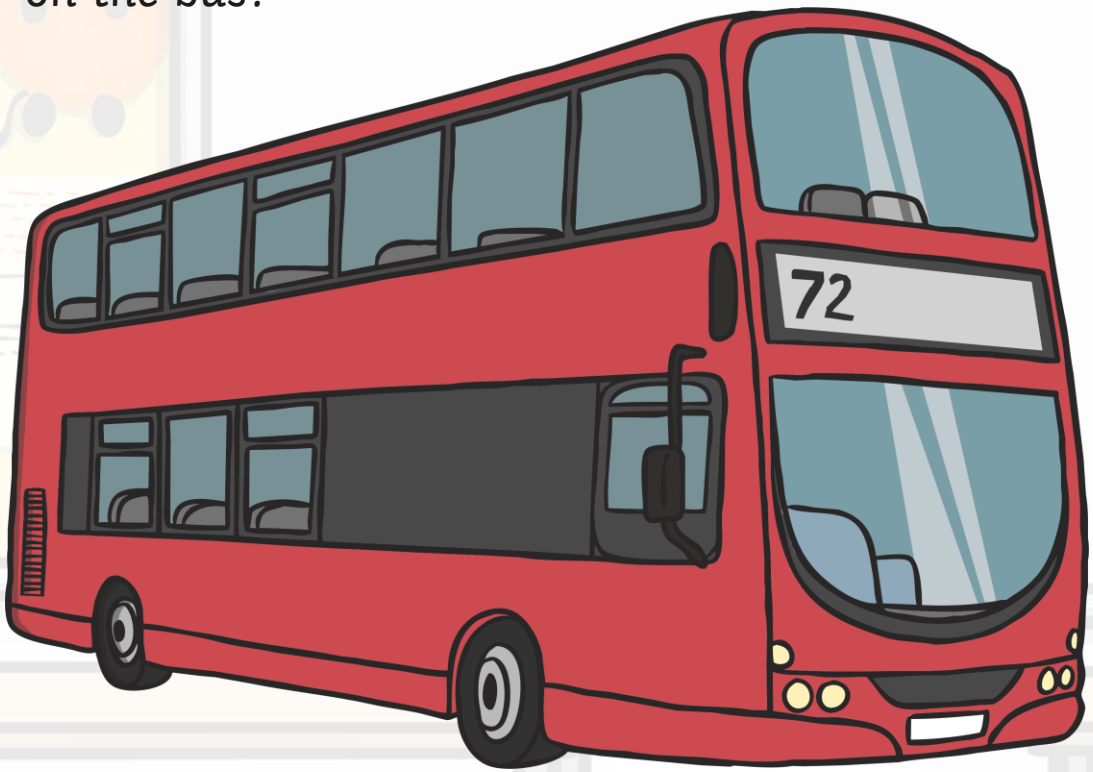

18 children were on a school bus. More children got on at the next stop. There were now 25 children on the bus. How many children got on the bus?

7 children

REGENT STUDIES
Focused education on life's walk!
www.regentstudies.com

Tuesday

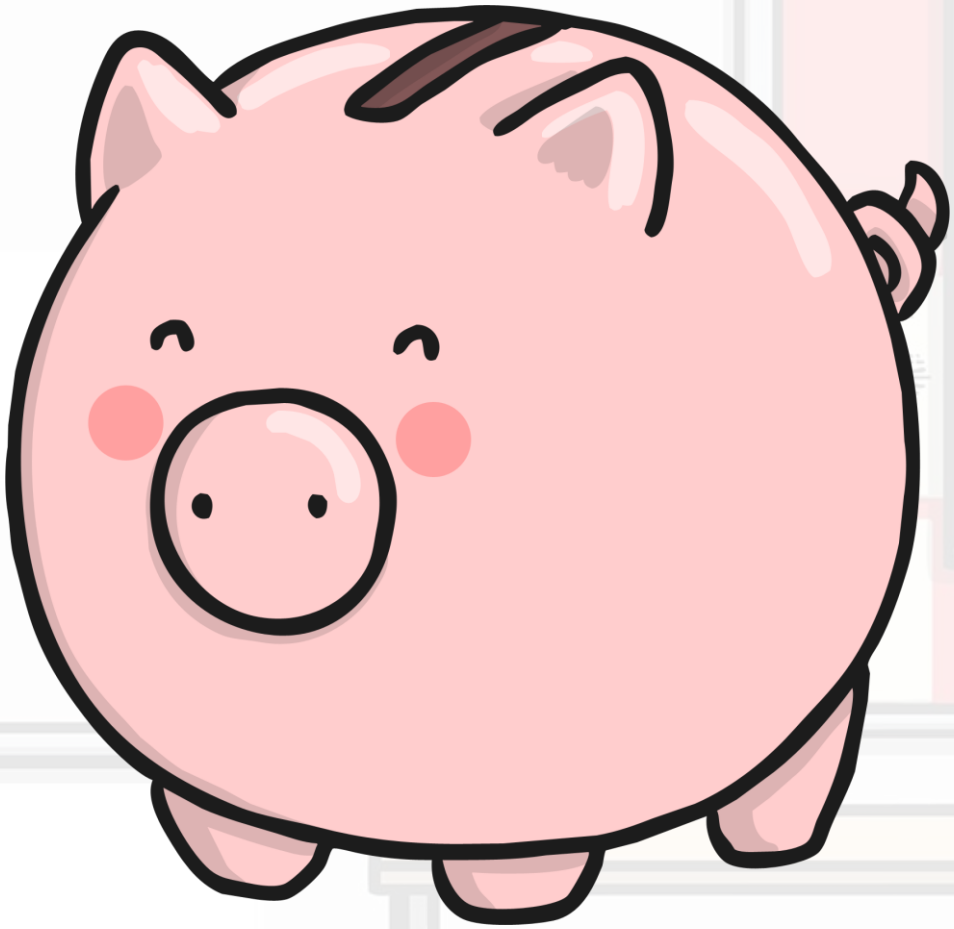

Shauna has €34. How many more euros does she have to save to have €48?

€14

REGENT STUDIES
Focused education on life's walk!
www.regentstudies.com

Wednesday

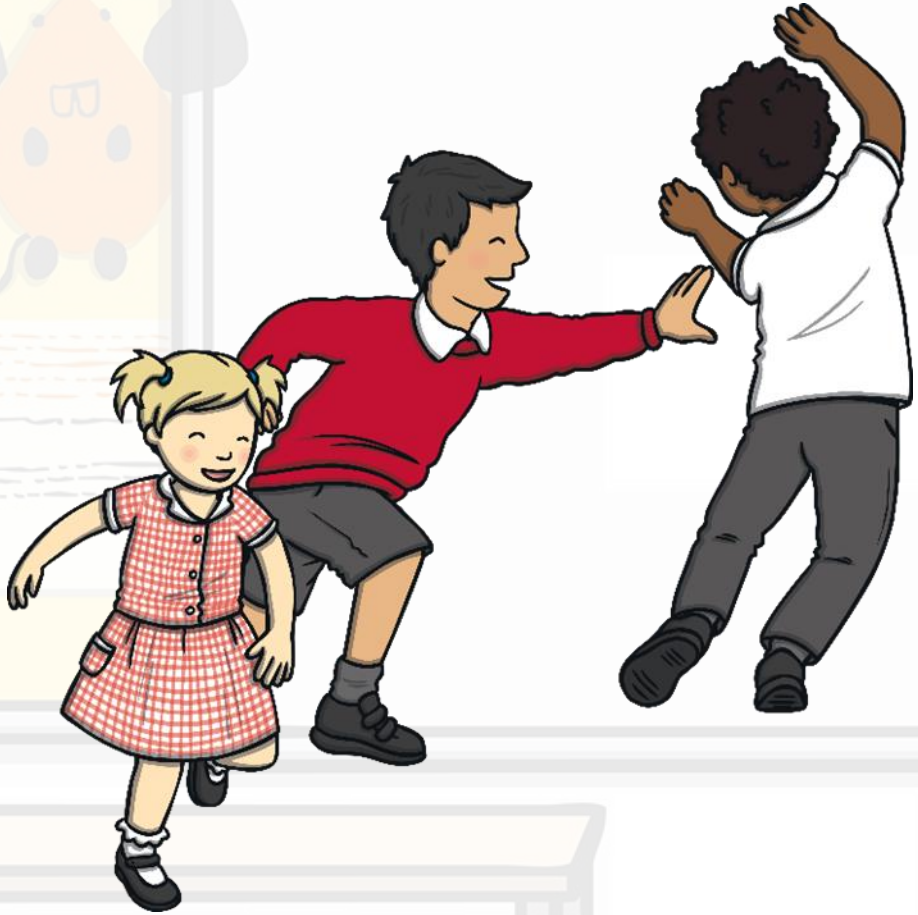

There were 28 girls and 35 boys in the yard at lunch time. How many children were there in the yard altogether ?

63 children

REGENT STUDIES
Focused education on life's walk!
www.regentstudies.com

Thursday

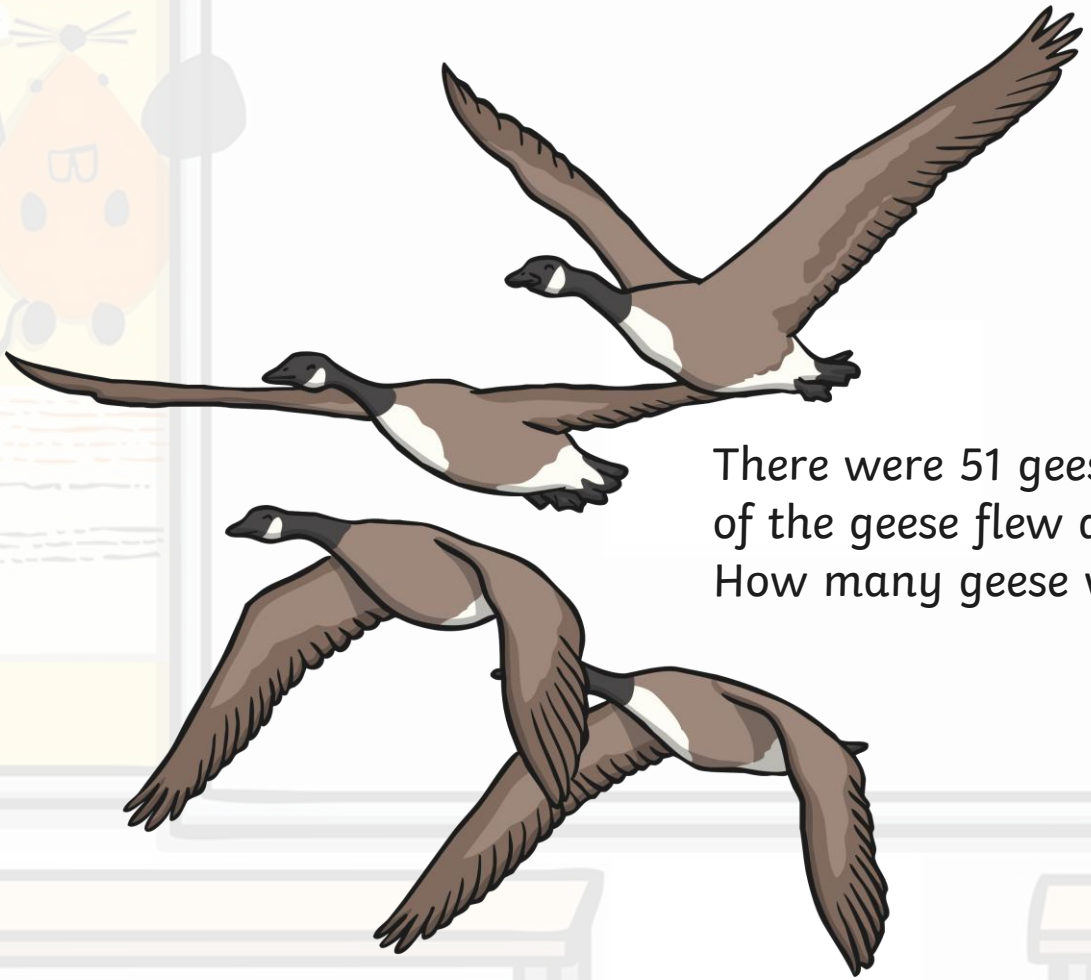

There were 51 geese in the Tom's field. 28 of the geese flew away.
How many geese were left in Tom's field?

23 geese

REGENT STUDIES
Focused education on life's walk!
www.regentstudies.com

Friday

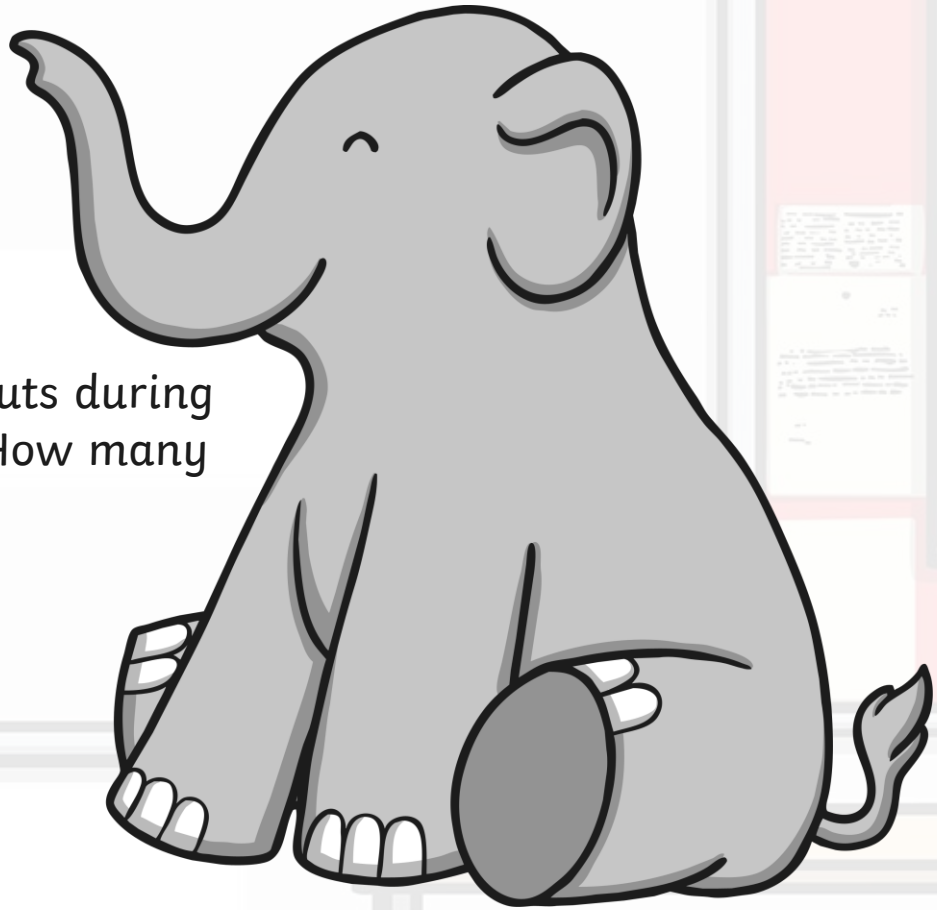

An elephant was given 47 peanuts during the show. She ate 29 of them. How many peanuts did she have left?

18 peanuts

REGENT STUDIES
Focused education on life's walk!
www.regentstudies.com

REGENT STUDIES

Focused education on life's walk!

www.regentstudies.com